Name _____ Identification

Types of Leaves

Study these examples of the three types of leaves.

needle

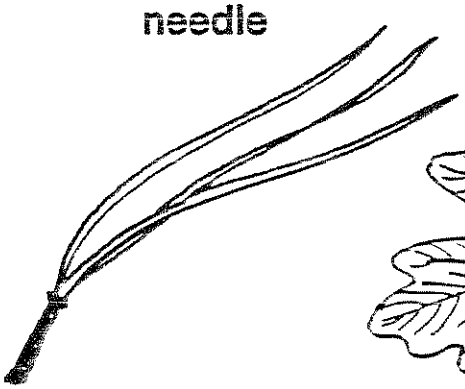

simple leaf

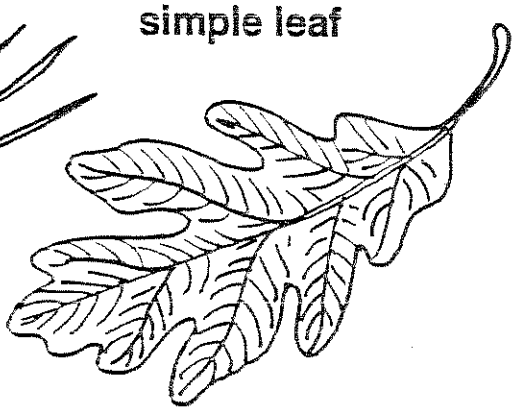

compound leaf

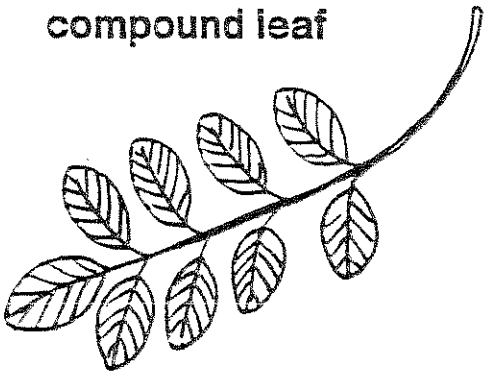

Write **needle**, **simple**, or **compound** under each leaf shown below.

1.

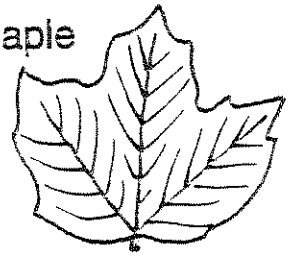

maple

_____

2.

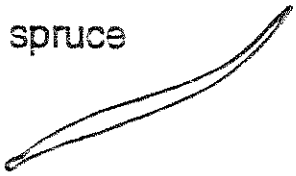

spruce

_____

3.

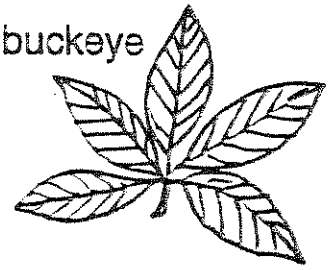

buckeye

_____

4.

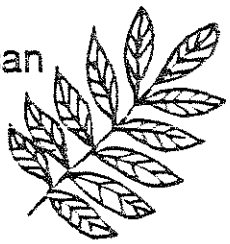

pecan

_____

5. elm

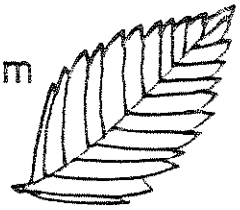

_____

6.

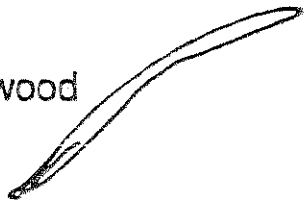

redwood

_____

7.

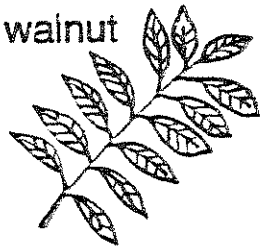

black walnut

_____

8.

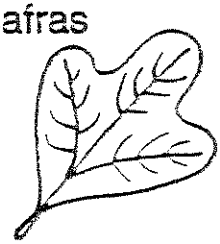

sassafras

_____

9. fir

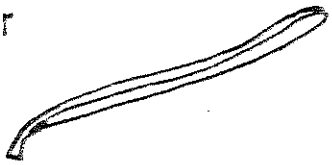

_____